
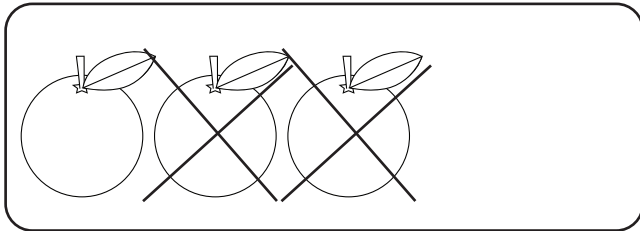



Name _____




$$4 - 2 = \square$$



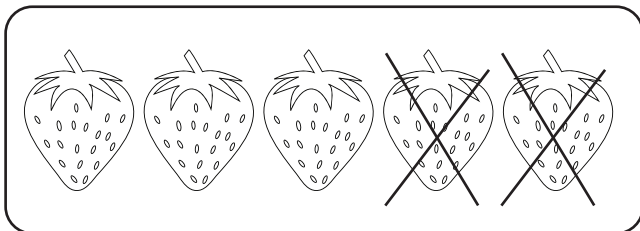
$$3 - 2 = \square$$



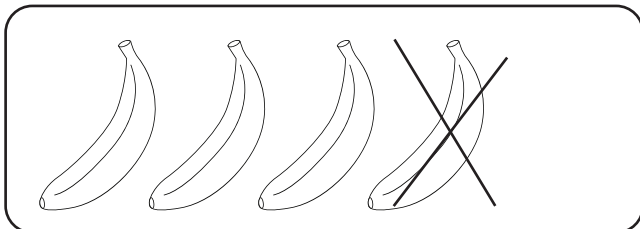
$$5 - 3 = \square$$



$$5 - 1 = \square$$



$$5 - 2 = \square$$



$$4 - 1 = \square$$